+/4//*

KS2 Maths Organiser Y6 SATs

presents GENIUS MATHS

MISSING LENGTHS FROM DIAGRAMS

Help Code : 026

22

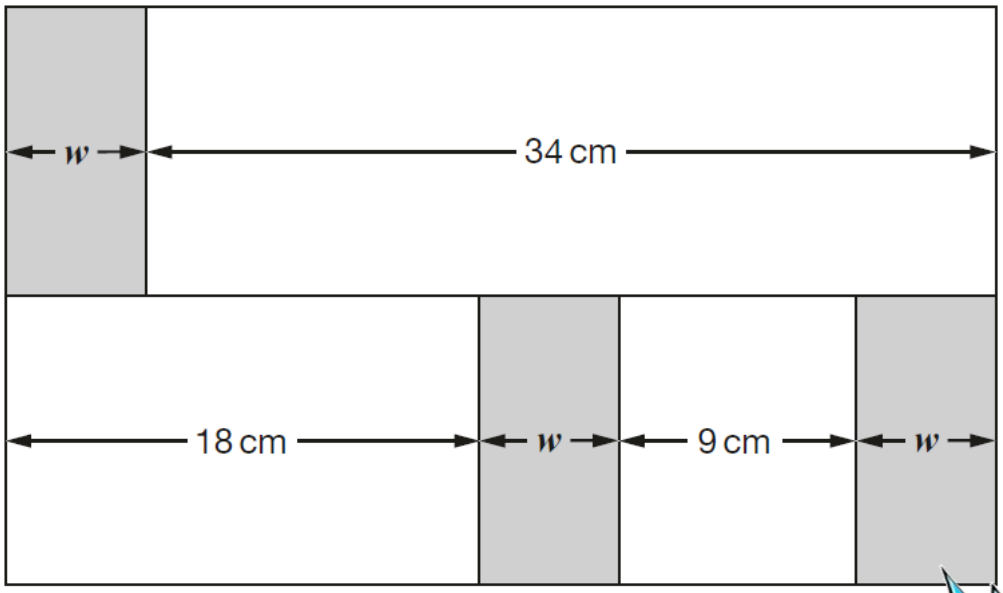

In this diagram, the shaded rectangles are all of equal width (w).

Not to scale

Calculate the width (w) of one shaded rectangle.

LAST YEARS questions

Show your method

cm

13

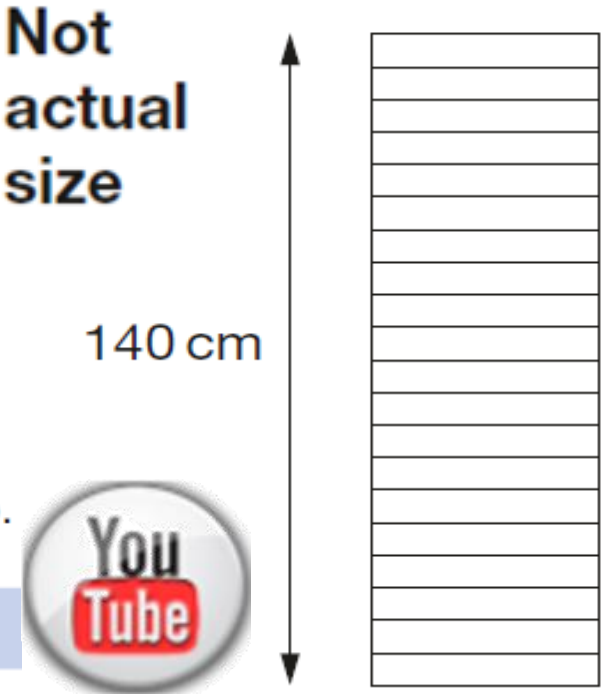

A stack of 20 identical boxes is 140 cm tall.

Stefan takes **three** boxes off the top.

How tall is the stack now?

Show your method

cm

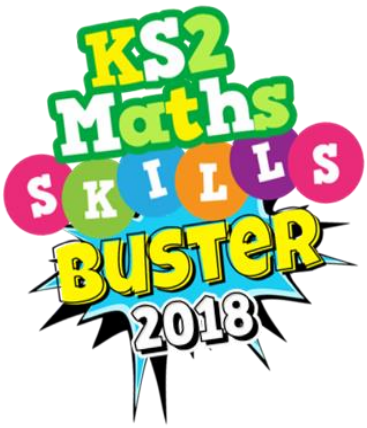

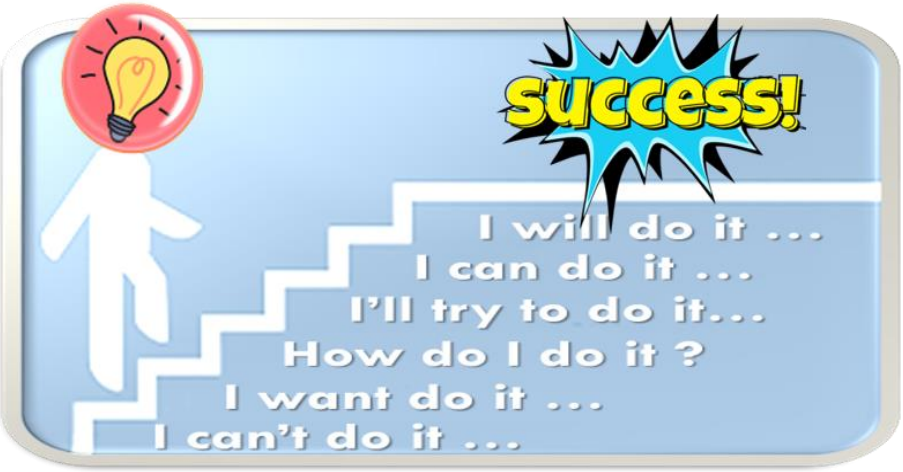

Y6 SATs

Missing Lengths on Diagrams BOOSTER

Help Code : 026

2009A KS2 Q24

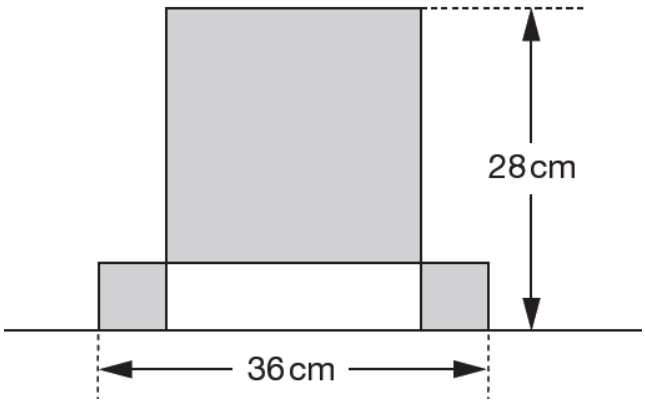

This design has **one large square** and **two identical small squares**.

The design measures 36 centimetres by 28 centimetres.

Calculate the length of a side of the **large** square

Show your **working**. You may get a mark.

cm

2010A KS2 Q13

Liam has two different sizes of rectangle.

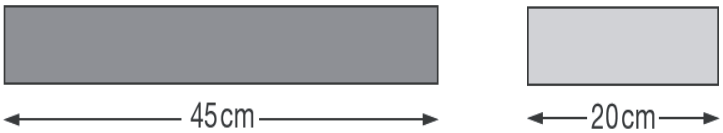

He makes this pattern with them

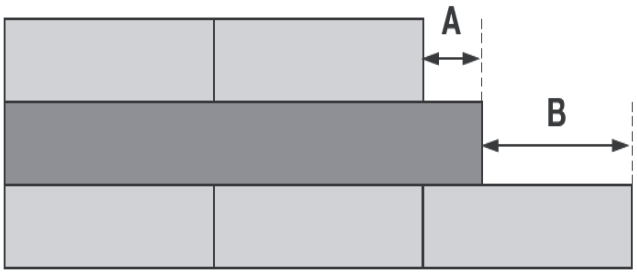

Not actual size

Calculate the lengths of **A** and **B**.

A = cm

B = cm

2011A KS2 Q25

Joe has two strips of card.

Each strip is 36 centimetres long.

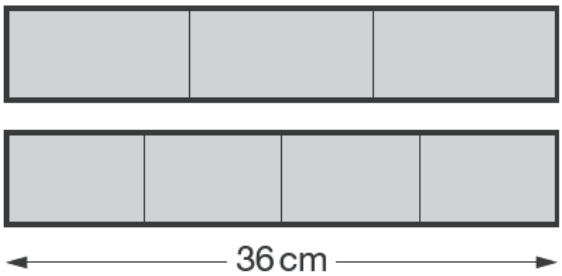

One strip is divided into three equal parts.

The other strip is divided into four equal parts.

Not actual size

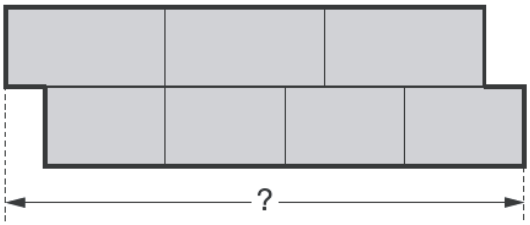

Joe uses the two strips to make this shape.

What is the total length of Joe's shape?

Show your working

cm

2005A KS2 Q24

Josh has some tiles.

Not actual size

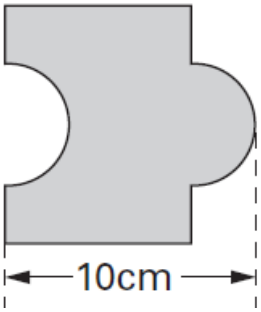

Each tile is 10cm long.

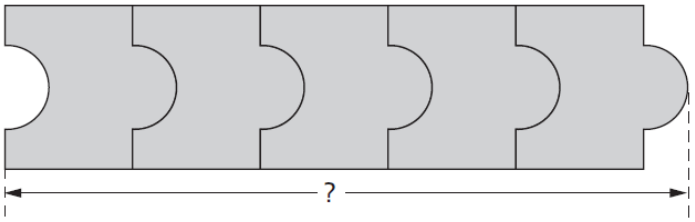

Calculate the length of **five** tiles fitted together.

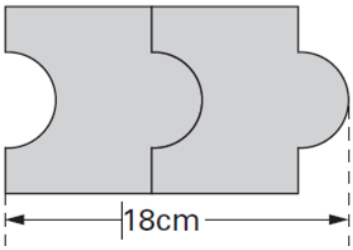

Two tiles fitted together are 18cm long.

Show your **working.** You may get a mark.

cm

2003A KS2 Q11

Martin has some bricks.

They are 12cm long, 6cm high and 6cm deep.

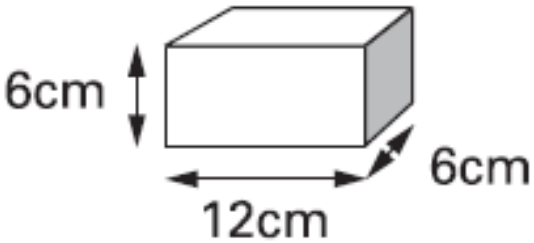

He builds this tower with **five** bricks.

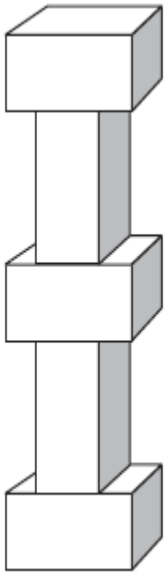

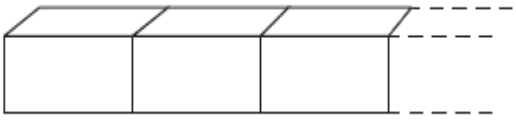

How tall is the tower?

cm

Each brick is 12cm long.

Martin makes a line of bricks **132cm long.**

How many bricks does he use?

2000A KS2 Q16

Kim has some rectangular tiles.

Each one is **4 centimetres** by **9 centimetres**.

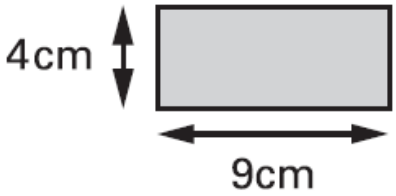

She makes a design with them.

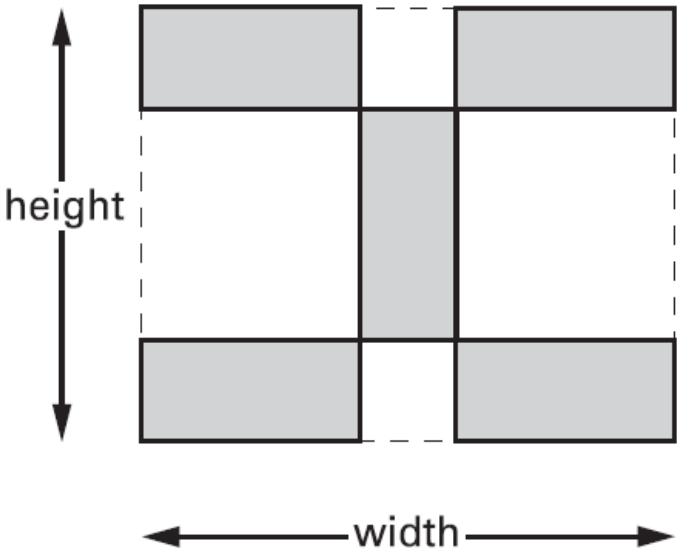

Calculate the **width** and **height** of her design.

width = cm

height = cm

2000A KS2 Q19

Liam has two rectangular tiles like this.

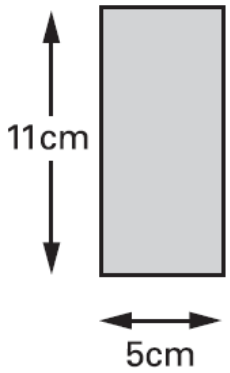

He makes this L shape.

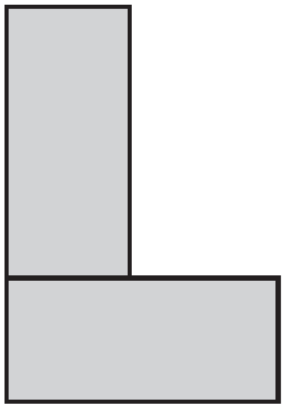

What is the **perimeter** of Liam's L shape?

cm